Numeracy Year 9 – Week 4: Space

STUDENT WORKSHEET

Department of Education and Training

Focus of the week

Interpreting geometric language

Question 1

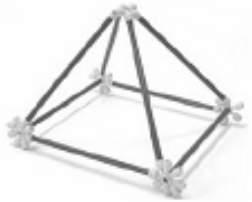

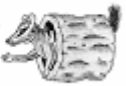

Jake made this square-based pyramid using

8 straws _____ and 5 joiners .

Jake wants to change this square-based pyramid into a cube.

How many **more** straws and joiners will he need to make a cube?

Write the answers on the lines.

_____ straws

_____ joiners

Question 2

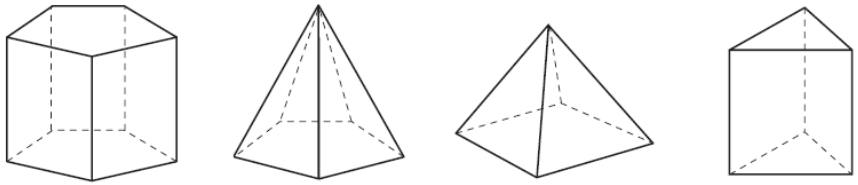

These diagrams represent three-dimensional objects.

Object 1 Object 2 Object 3 Object 4

Which object has 5 faces, 9 edges and 6 vertices?

- ○ Object 1
- ○ Object 2
- ○ Object 3
- ○ Object 4

© Department of Education and Training Western Australia, 2009

Department of Education and Training

Numeracy Year 9 – Week 4: Space

STUDENT WORKSHEET

Question 3

Which one of the following is a net of a 3D object with:

- exactly 5 faces; and
- exactly two parallel faces.

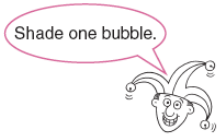

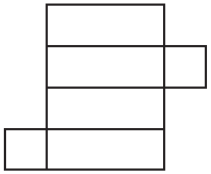

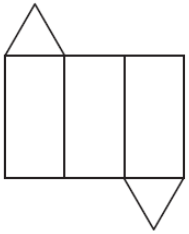

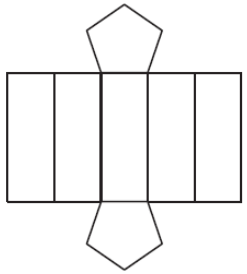

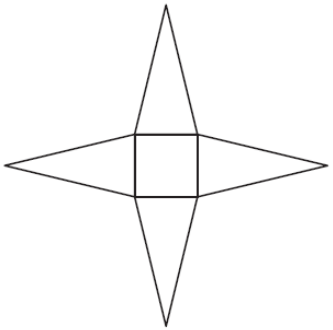

Challenge Question

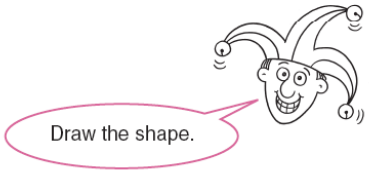

A certain type of polygon has the following properties:

- four sides; *and*
- exactly one pair of parallel sides.

In the space below, draw an example of the polygon.
Use geometric symbols to show the given information.

© Department of Education and Training Western Australia, 2009